Solve problems involving similar shapes where the scale factor is known or can be found

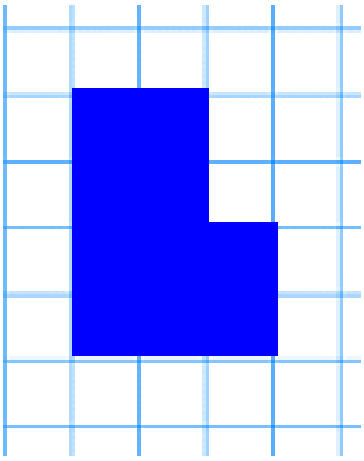

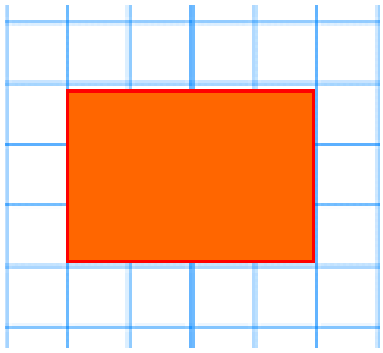

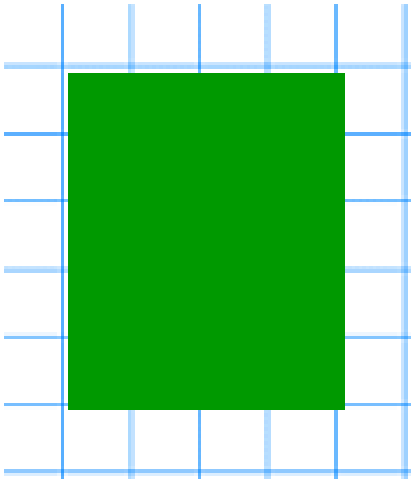

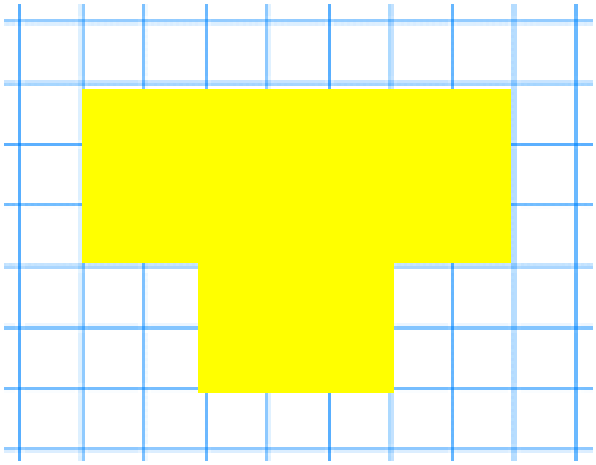

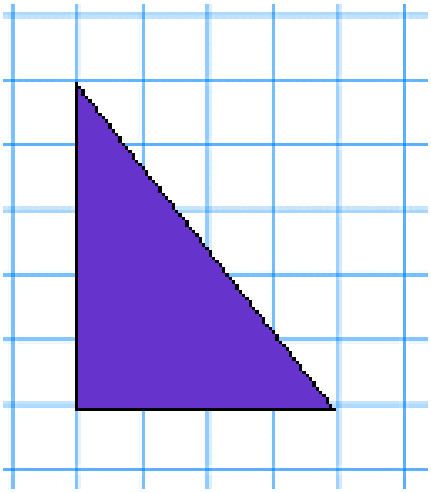

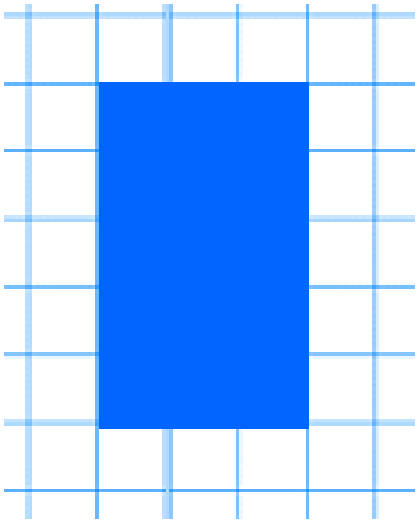

Enlarge each shape by scale factor by 3. Square paper on next page

Solve problems involving similar shapes where the scale factor is known or can be found

Solve problems involving similar shapes where the scale factor is known or can be found

Solve problems involving similar shapes where the scale factor is known or can be found

Solve problems involving similar shapes where the scale factor is known or can be found

Solve problems involving similar shapes where the scale factor is known or can be found

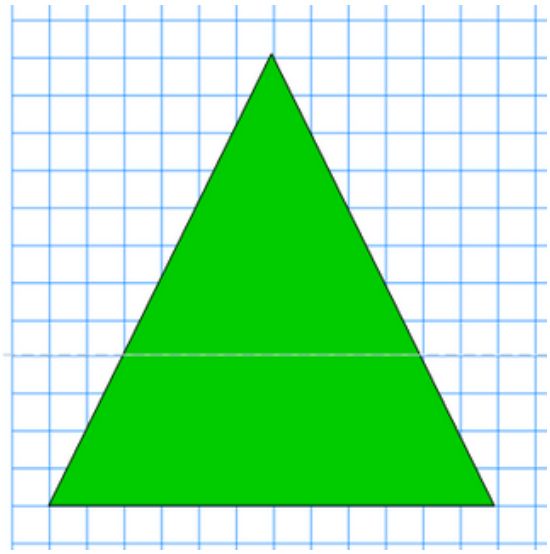

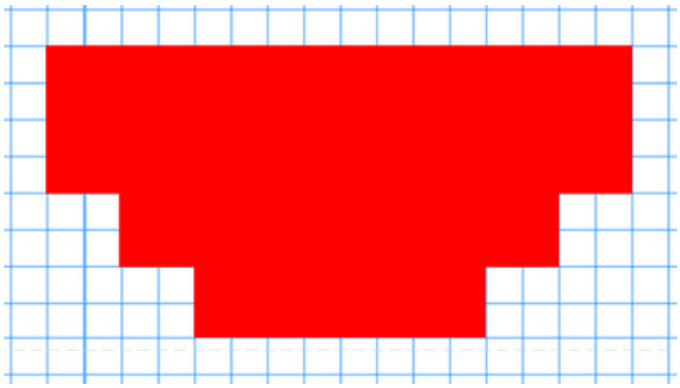

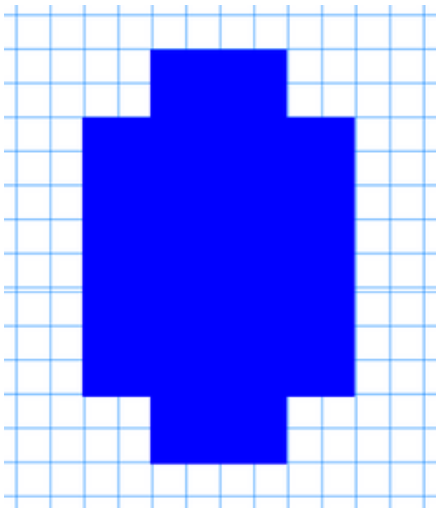

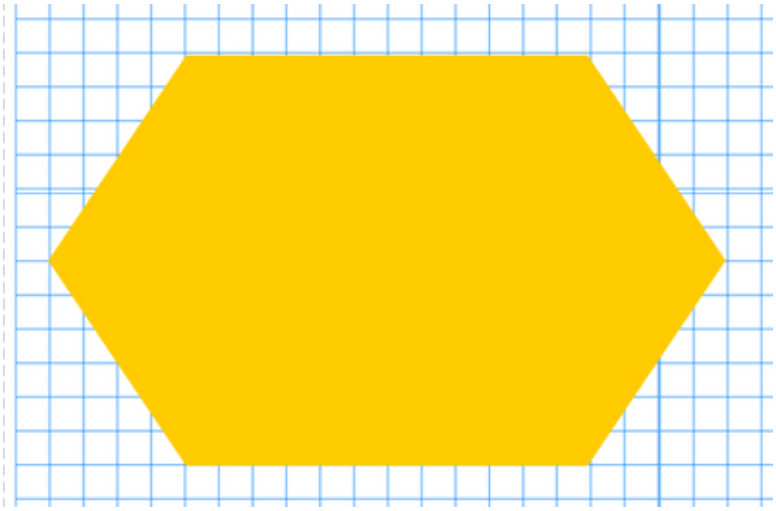

Reduce each shape by scale factor by 4

Use the squared paper on the next page

My Pocket Private Tutor

Solve problems involving similar shapes where the scale factor is known or can be found

Solve problems involving similar shapes where the scale factor is known or can be found

Solve problems involving similar shapes where the scale factor is known or can be found